Mental maths homework:

Know by heart addition facts up to 10. The total will not exceed 10.

Eg. 8+1= 6+3= 4 + 4 =

1.

10	
	2

2.

10	
5	

6.

10	
	5

7.

10	
	7

8.

10	
1	

9.

10	
	3

8.

10	
9	

9.

10	
	8

Write the words under each picture.
Remember to use either the split digraph a_e or i_e

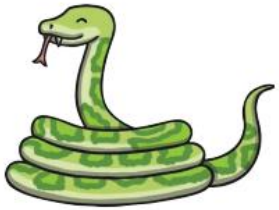	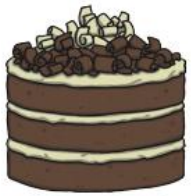	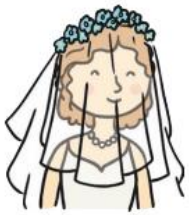
9	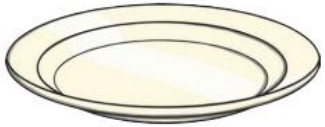	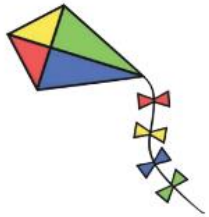