# Calculating the Area and Perimeter by Counting Squares

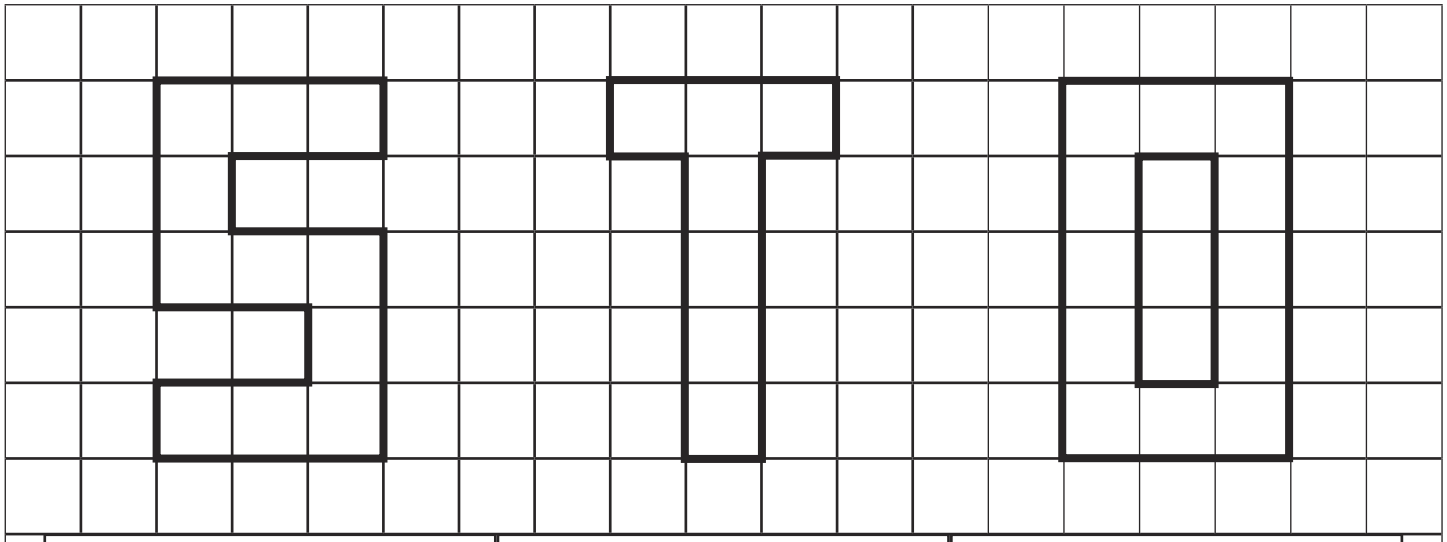

Count the squares to find the perimeter and area of the letter shapes

Top tip – make a mark in each square you have counted to save you counting it twice.

1. Area=_____

Perimeter=_____

2. Area=_____

Perimeter=_____

3. Area=_____

Perimeter=_____

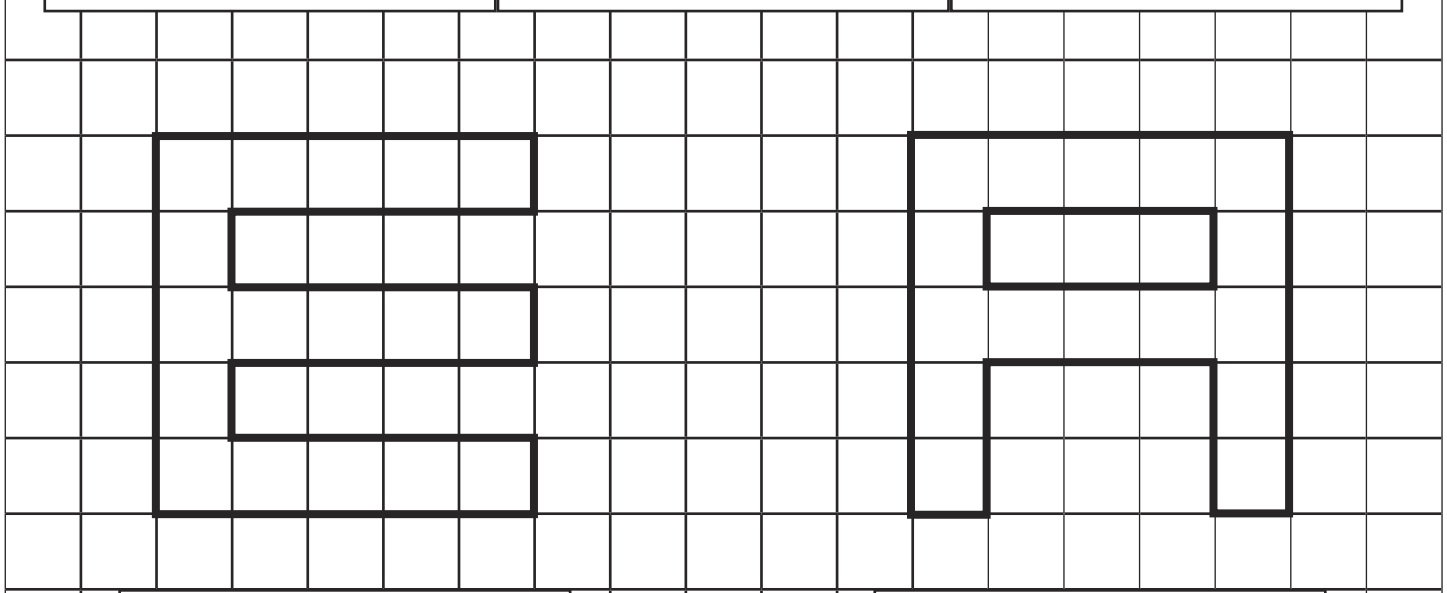

4. Area=_____

Perimeter=_____

5. Area=_____

Perimeter=_____



visit twinkl.co.za

6. Can you draw a letter shape with an area of 18 squares?



visit twinkl.co.za

# Calculating the Area and Perimeter by Counting Squares **Answers**

**Area:**

1. 11 squares
2. 7 squares
3. 12 squares
4. 17 squares
5. 16 squares
6. Answers will vary.

**Perimeter:**

1. 24 squares
2. 16 squares
3. 16 squares
4. 36 squares
5. 24 squares
6. Answers will vary.



visit twinkl.co.za